DIGITAL LOGIC CIRCUITS

V.Ryan © 2000 - 2009

On behalf of The World Association of Technology Teachers

W.A.T.T.

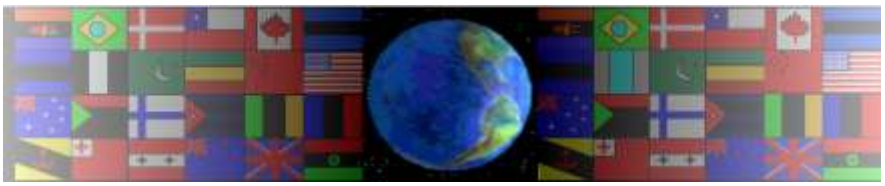

World Association of Technology Teachers

This exercise can be printed and used by teachers and students. It is recommended that you view the website (www.technologystudent.com) before attempting the design sheet .

THESE MATERIALS CAN BE PRINTED AND USED BY TEACHERS AND STUDENTS.
THEY MUST NOT BE EDITED IN ANY WAY OR PLACED ON ANY OTHER MEDIA INCLUDING WEB SITES AND INTRANETS.
NOT FOR COMMERCIAL USE.
THIS WORK IS PROTECTED BY COPYRIGHT LAW.
IT IS ILLEGAL TO DISPLAY THIS WORK ON ANY WEBSITE/MEDIA STORAGE OTHER THAN www.technologystudent.com

BASIC LOGIC GATE - CIRCUITS

V.Ryan © 2009 World Association of Technology Teachers

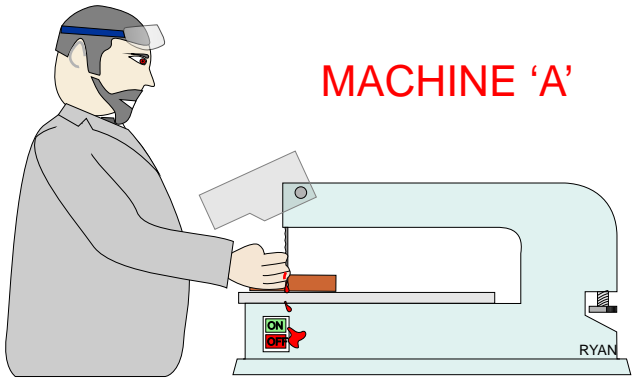

In manufacturing industry safe use of machines is very important. All machines should be set up in such a way that it is impossible for the machine operator to have an accident. Machine 'A' is unsafe because it can turned on and used when the guard is out of position.
Alternatively, machine 'B' has been fitted with a logic circuit. It is designed to ensure that the guard is in the correct position and the 'ON' switch is pressed simultaneously, before the machine will work.

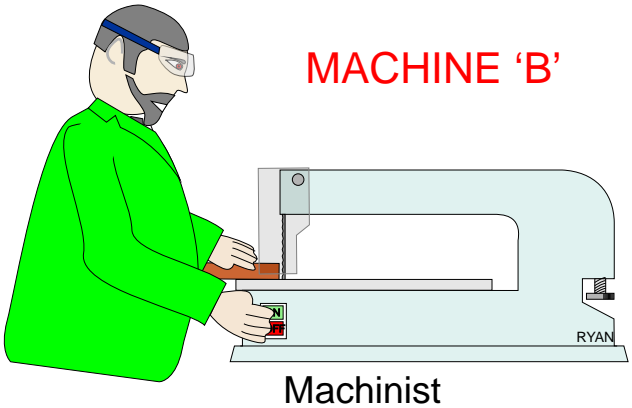

Machinist
uses an unsafe machine

Machinist
uses a safe machine

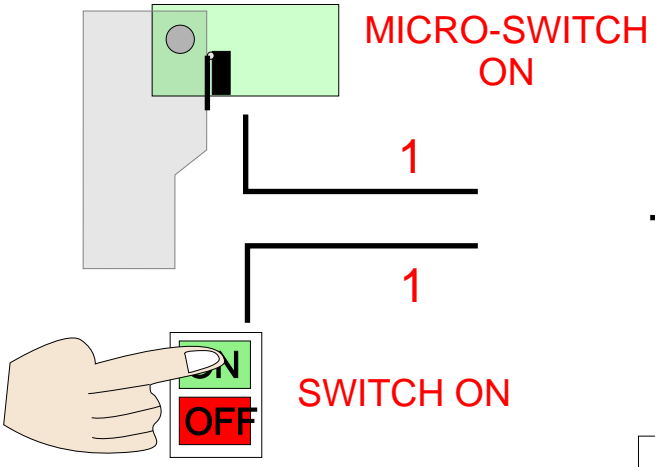

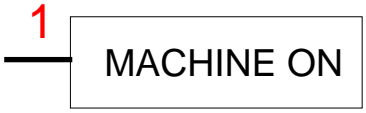

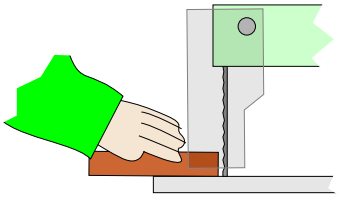

The diagram below shows the micro-switch has been switched on as the guard is in the right position. Also, the 'ON' switch has been pressed simultaneously. This means that the logic states of both inputs are 1 (true, on, high, up).

Complete the diagram by drawing the correct logic gate that allows the machine to work.

Complete the Truth Table for the logic gate.

Draw the correct logic symbol alongside the truth table.

ON

AND gate

A	B	Q

INPUT

A

B

OUTPUT

Q

BASIC LOGIC GATE - CIRCUITS

V.Ryan © 2009 World Association of Technology Teachers

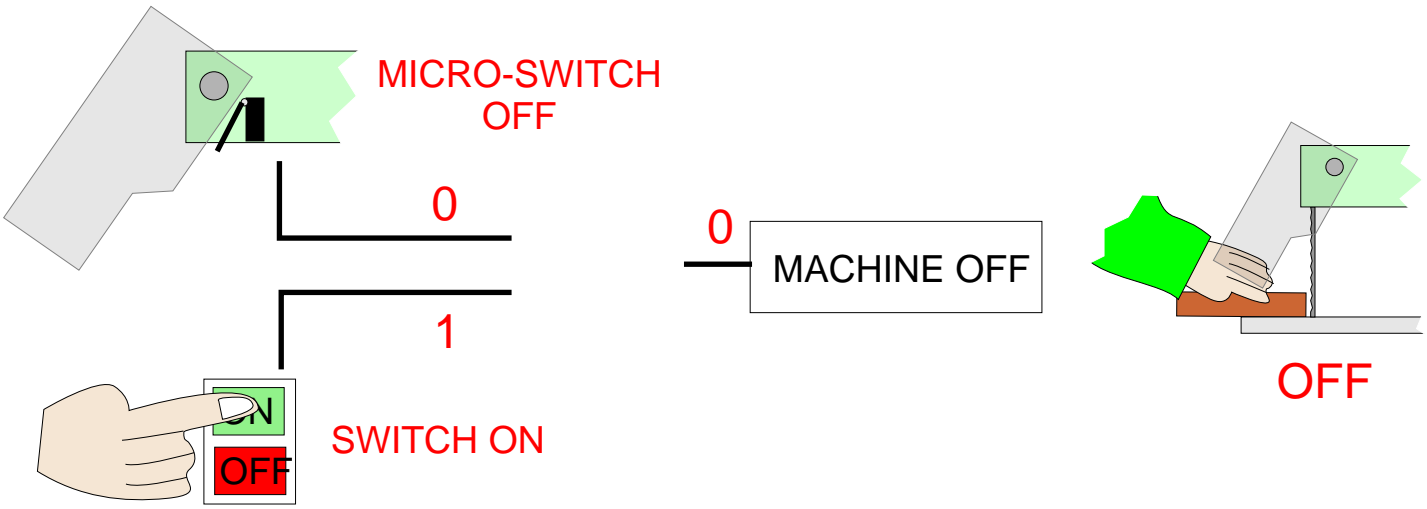

The diagram below shows the machine not working.

Draw the gate symbol in position.

Why does the machine not work? Write a detailed answer.

In the space below draw an alternative gate or series of gates that will give the same output. It should allow the machine to work when the guard is in the correct position and the switch is pressed. I should prevent the machine from working when the guard is not in the right position and the switch is not pressed.

DIAGRAM / LOGIC CIRCUIT

EXPLANATORY NOTES